OCR
Oxford Cambridge and RSA

H

Thursday 4 November 2021 – Morning

GCSE (9–1) Mathematics

J560/05 Paper 5 (Higher Tier)

Time allowed: 1 hour 30 minutes

You can use:
- geometrical instruments
- tracing paper

Do not use:
- a calculator

Please write clearly in black ink. **Do not write in the barcodes.**

Centre number | | | | | | Candidate number | | | | |

First name(s) _____

Last name _____

INSTRUCTIONS
- Use black ink. You can use an HB pencil, but only for graphs and diagrams.
- Write your answer to each question in the space provided. You can use extra paper if you need to, but you must clearly show your candidate number, the centre number and the question numbers.
- Answer **all** the questions.
- Where appropriate, your answer should be supported with working. Marks might be given for using a correct method, even if your answer is wrong.

INFORMATION
- The total mark for this paper is **100**.
- The marks for each question are shown in brackets **[ ]**.
- This document has **20** pages.

ADVICE
- Read each question carefully before you start your answer.

© OCR 2021 [601/4606/0]
DC (KN/SG) 300343/7
OCR is an exempt Charity

Answer **all** the questions.

1 Work out.

$3\frac{4}{7} \times \frac{7}{10}$

Give your answer as a mixed number in its simplest form.

..... **[3]**

2 **(a)** Azmi is given this question.

Write 40 as a product of prime factors. Give your answer in index form.

Azmi's answer is $2 \times 2 \times 2 \times 5$.

Is Azmi correct?
Explain your answer.

.....

..... **[1]**

(b) Find the value of x.

$\frac{1}{16} = 2^x$

(b) $x =$ ..... **[1]**

© OCR 2021

3 A car mechanic has a tin containing 5 litres of engine oil.
Each week they use 450 millilitres of this oil for their vehicles.

The car mechanic says

After 9 weeks I will have used over 80% of the oil in this tin.

Are they correct?
Show how you decide.

.....

..... **[5]**

© OCR 2021

4

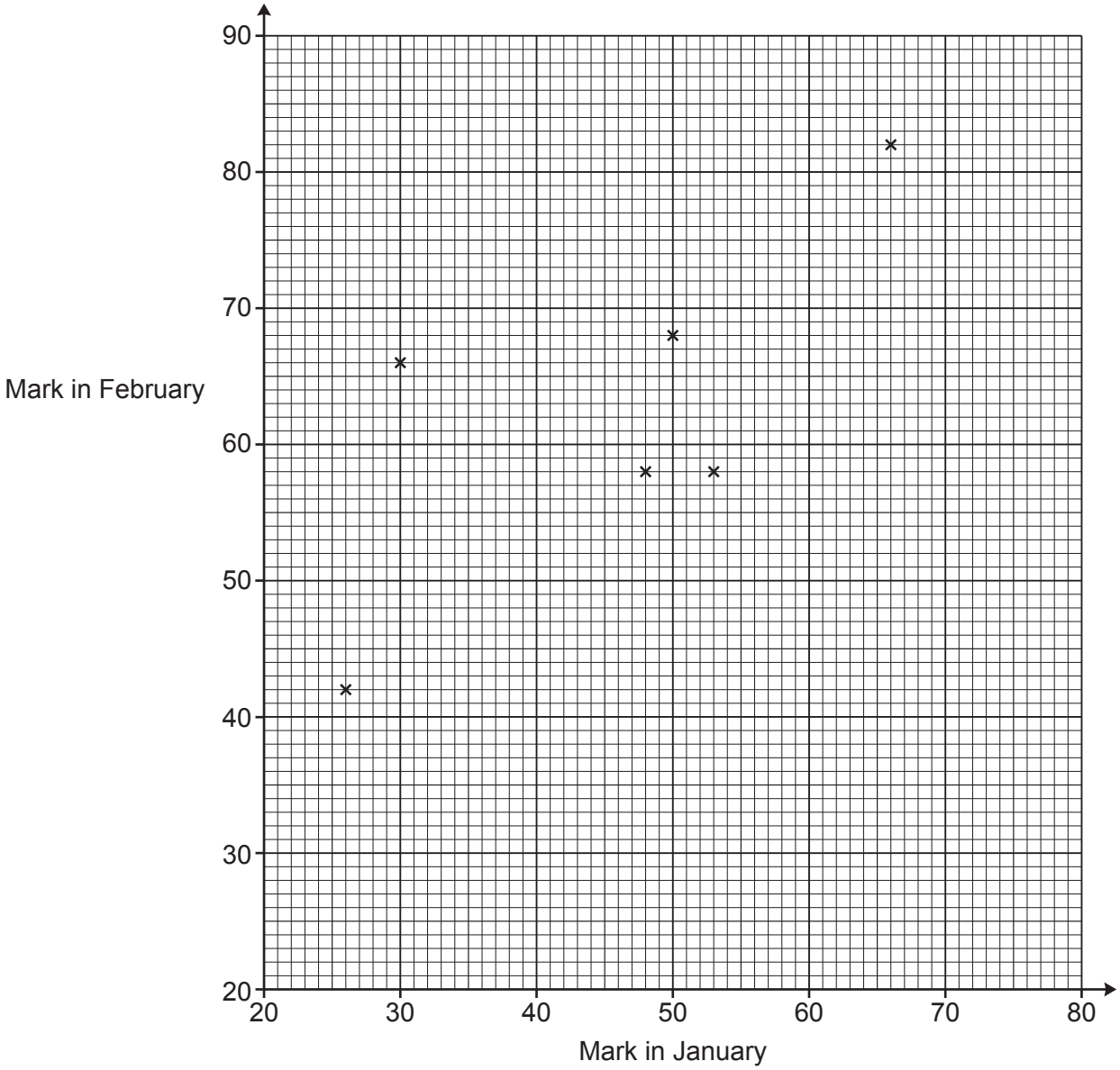

The table shows the marks obtained by 10 students in spelling tests in January and February.

Mark in January	26	53	50	48	30	66	70	44	37	38
Mark in February	42	58	68	58	66	82	86	60	48	50

The marks for the first six students are plotted on the scatter diagram.

(a) Plot the marks for the remaining four students. **[2]**

(b) Describe the type of correlation shown in the completed scatter diagram.

..... **[1]**

© OCR 2021

(c) **(i)** On the scatter diagram, **circle** the student that made the greatest improvement in their marks from January to February. **[1]**

(ii) Work out the percentage change in this student's marks from January to February.

(c)(ii) ..... % **[3]**

(d) Another student, Kai, scored 79 marks in the test in January but was absent for the test in February.

Kai says

I could use a line of best fit on the scatter diagram to estimate the marks I may have achieved in the test in February.

Is Kai's method reliable?
Give a reason for your answer.

.....

..... **[1]**

© OCR 2021

5

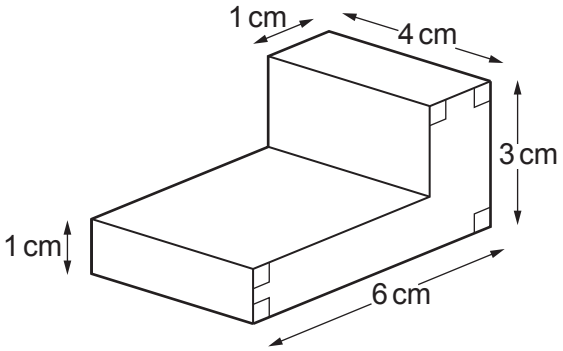

Work out the volume of this prism.

Not to scale

..... cm^3 **[4]**

© OCR 2021

6

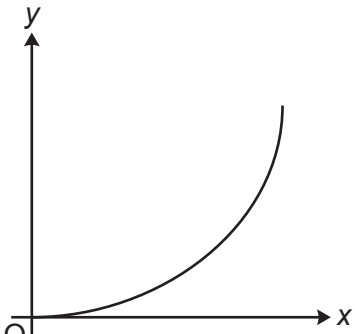

Graph A

Here are sketches of five graphs.

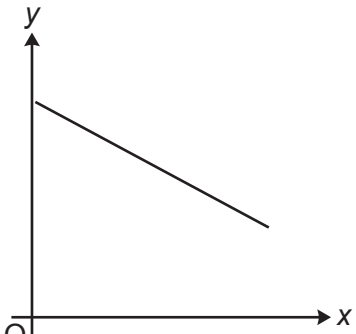

Graph B

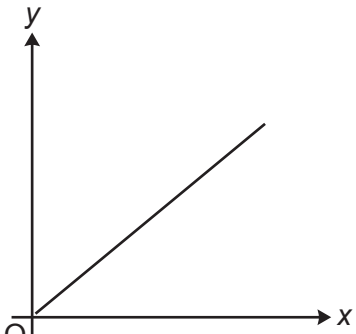

Graph C

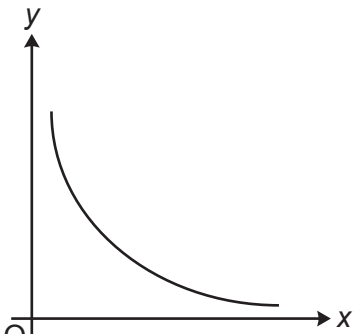

Graph D

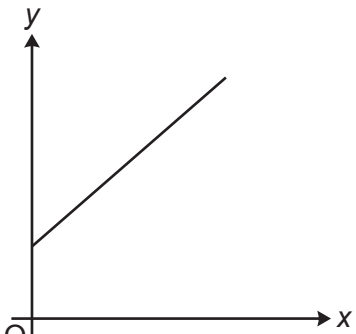

Graph E

Write the letter of the graph that represents the following relationships.

(a) y is directly proportional to x.

(a) ..... **[1]**

(b) y is inversely proportional to x.

(b) ..... **[1]**

© OCR 2021

7 **(a)** Solve the inequality.

$4(x - 3) < x$

(a) ..... **[3]**

(b)

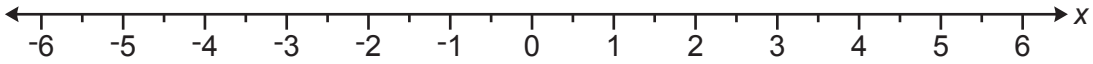

Show your answer to **part (a)** on the number line.

[2]

© OCR 2021

8 **(a)** Complete the table for $y = \frac{6}{x}$.

x	-6	-3	-2	-1	1	2	3	6
y	-1	-2		-6	6	3	2	1

[1]

(b)

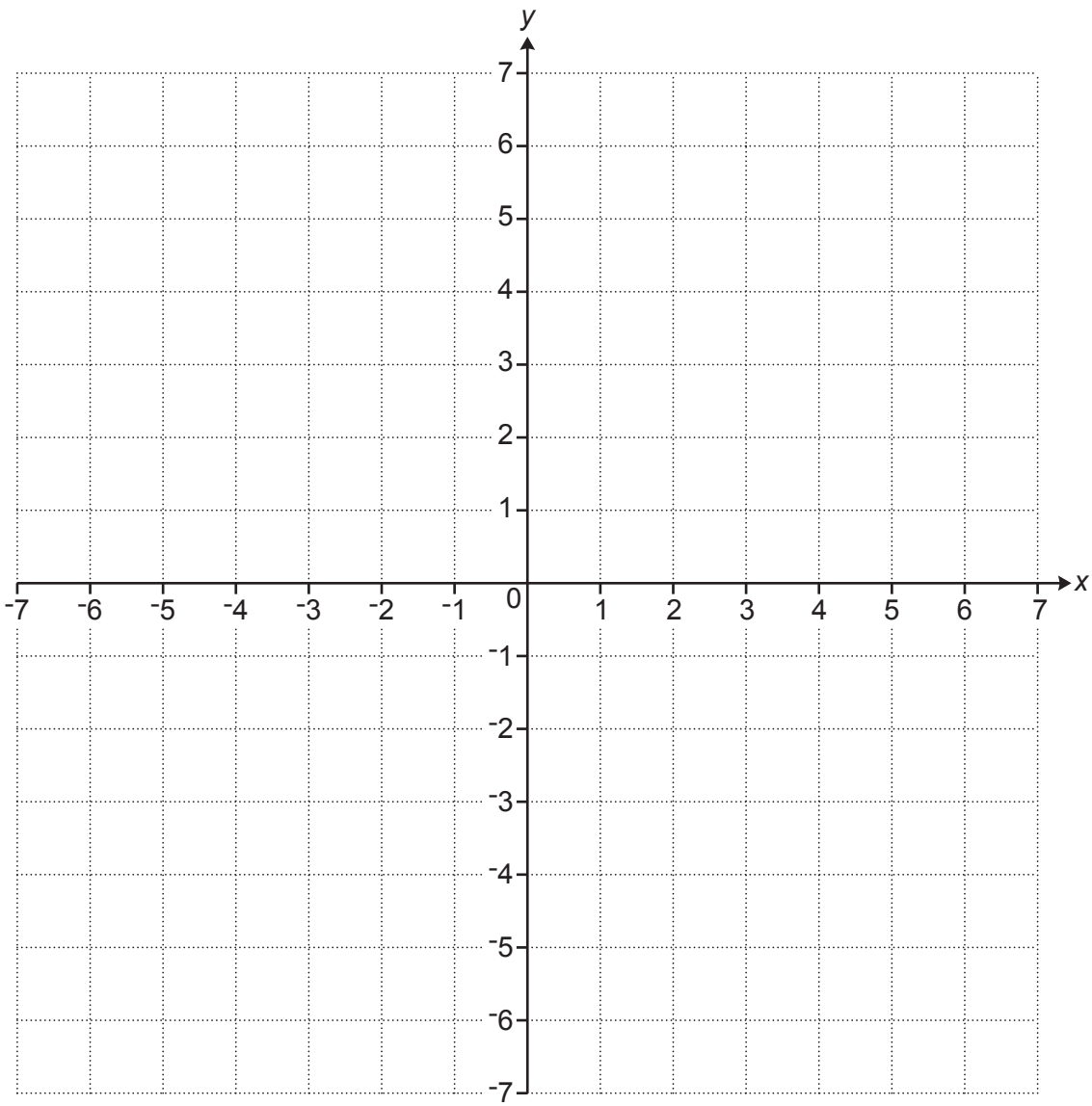

Draw the graph of $y = \frac{6}{x}$ for $-6 \leqslant x \leqslant 6,\ x \neq 0$.

[3]

© OCR 2021

9 A worker received a 10% pay increase in 2017 and a further 10% pay increase in 2018.
The worker says

Over these two years, my pay increased by 10% + 10% = 20%.

The worker is incorrect.

Work out the correct percentage increase.
You must show your working.

..... **[5]**

10 Force is measured in newtons (N).
A force of 198.5 N is applied to a rectangular surface of length 4.9 cm and width 4.1 cm.

Work out an **estimate** of the pressure, in N/cm^2, applied to this rectangular surface.

[The formula for pressure is: Pressure $= \frac{\text{Force}}{\text{Area}}$]

..... N/cm^2 **[4]**

© OCR 2021

11

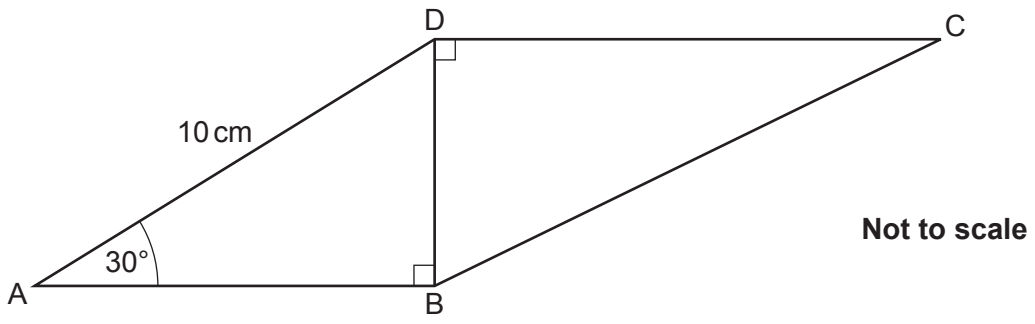

The diagram shows a quadrilateral ABCD.

AD = 10 cm, angle BAD = 30° and angle ABD = angle BDC = 90°.

The ratio of length BD to length DC is 1 : 2.4 .

Work out length BC.
You must show your working.

..... cm **[7]**

© OCR 2021

12

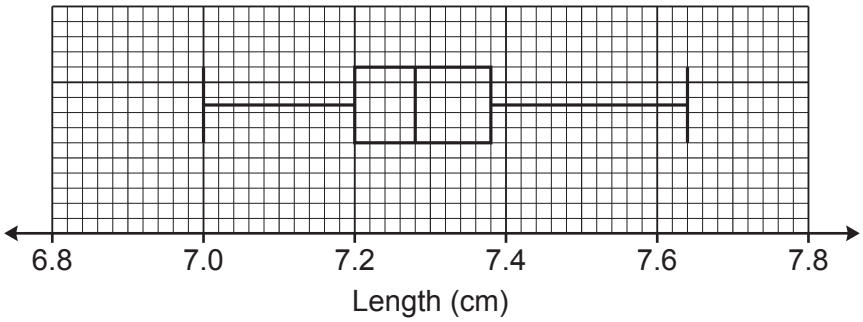

The box plot shows the distribution of the lengths, in cm, of 60 full-grown mice owned by a pet shop.

(a) Find the range.

(a) .....cm **[2]**

(b) Work out the number of these mice that have a length of at least 7.2 cm.

(b) ..... **[2]**

(c) Sam owns 5 full-grown mice.
Sam picks the third longest mouse and measures its length.
Sam then looks at the box plot.

Sam says

This mouse is 7.35cm long.
Therefore, the mice I own are longer than the full-grown mice owned by the pet shop.

(i) Give a mathematical reason to support Sam's conclusion.

.....

..... **[1]**

(ii) Give a mathematical reason why Sam's conclusion may be unreliable.

.....

..... **[1]**

© OCR 2021

13 **(a)** Write $\frac{3}{11}$ as a recurring decimal.

(a) ..... **[2]**

(b) Write $0.4\dot{8}$ as a fraction in its simplest form.

(b) ..... **[3]**

© OCR 2021

14 Two solid ornaments are mathematically similar.
The larger ornament is twice as tall as the smaller ornament.

The smaller ornament has a volume of $50\,\text{cm}^3$.

Work out the volume of the larger ornament.

..... cm^3 **[2]**

15 Write $\sqrt{20} + \sqrt{45}$ in the form $k\sqrt{5}$.

..... **[3]**

© OCR 2021

16 In a group of 60 students, 40 own a smartphone, 27 own a tablet and 8 own neither.

A student is chosen at random from those that own a tablet.

Find the probability that they also own a smartphone.
You must show your working.

..... **[5]**

© OCR 2021

17 Simplify fully.

$$\frac{2x^2 - 50}{x^2 + 7x + 10}$$

..... **[5]**

© OCR 2021

18

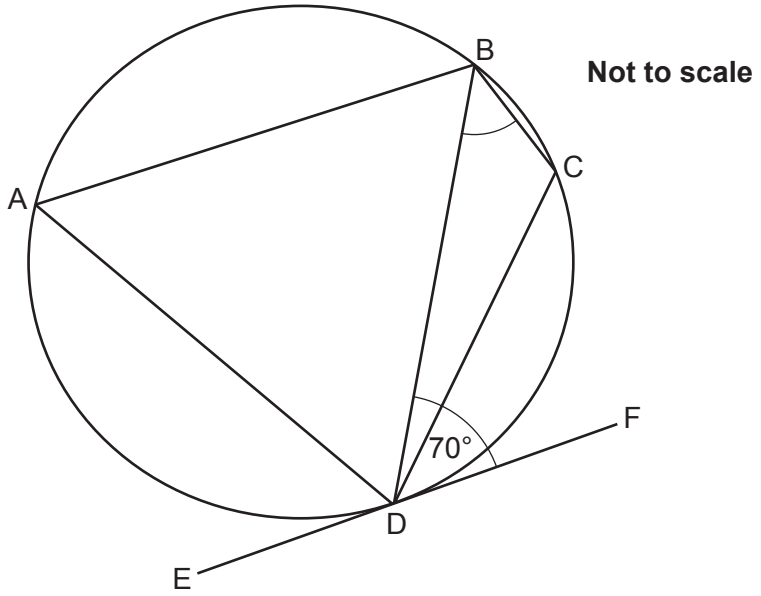

A, B, C and D are points on the circumference of a circle.

EF is the tangent to the circle at D.

Angle BDF = 70°.

The ratio angle BCD : angle CBD is 5 : 2.

Work out angle CBD.
You must show your working.

..... ° **[5]**

© OCR 2021

19 The point $(5, 7\sqrt{2})$ lies on the circumference of a circle, centre (0, 0).

Find the equation of the circle.

..... **[4]**

20 $x^2 - 2y = 5$ and $4y + z = 7$.

Write z in terms of x.
Give your answer in its simplest form.

..... **[4]**

© OCR 2021

21

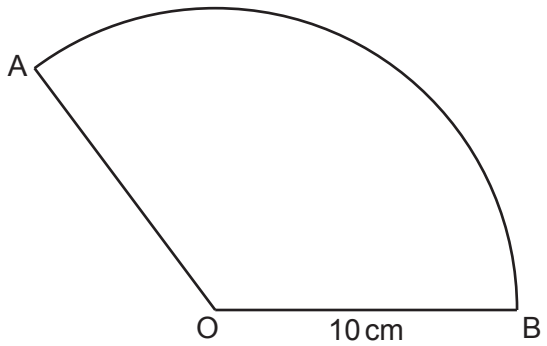

AOB is a sector of a circle, centre O and radius 10 cm.

Not to scale

The area of the sector is 40π cm^2.

Work out the perimeter of the sector.
Give your answer in the form $a + b\pi$, where a and b are integers.
You must show your working.

..... cm **[6]**

Turn over for Question 22

© OCR 2021

22 n is a positive integer.

Prove that $(2n+1)(n-3)(n+2)+3n(n+7)$ is always even.

..... **[6]**

END OF QUESTION PAPER

OCR
Oxford Cambridge and RSA

Copyright Information

OCR is committed to seeking permission to reproduce all third-party content that it uses in its assessment materials. OCR has attempted to identify and contact all copyright holders whose work is used in this paper. To avoid the issue of disclosure of answer-related information to candidates, all copyright acknowledgements are reproduced in the OCR Copyright Acknowledgements Booklet. This is produced for each series of examinations and is freely available to download from our public website (www.ocr.org.uk) after the live examination series.

If OCR has unwittingly failed to correctly acknowledge or clear any third-party content in this assessment material, OCR will be happy to correct its mistake at the earliest possible opportunity.

For queries or further information please contact The OCR Copyright Team, The Triangle Building, Shaftesbury Road, Cambridge CB2 8EA.

OCR is part of the Cambridge Assessment Group; Cambridge Assessment is the brand name of University of Cambridge Local Examinations Syndicate (UCLES), which is itself a department of the University of Cambridge.

© OCR 2021