Order Objects and Numbers

1. True or false? Each sequence is ordered from smallest to greatest.

A.

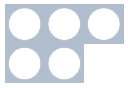	29	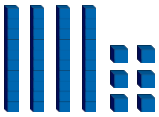	51	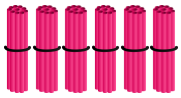

B.

82	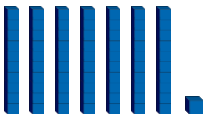	50	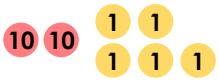	seven

C.

twelve	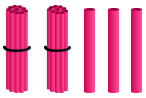	34	68	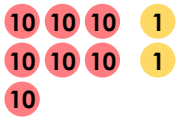

2. Draw arrows between three number representations ordering them from greatest to smallest.

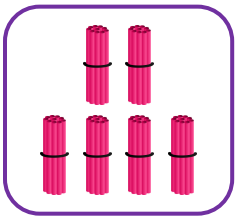

25

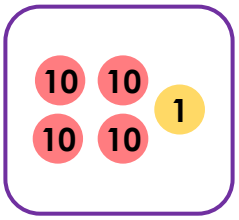

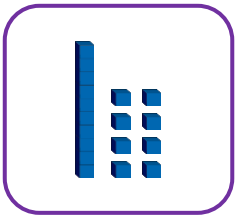

nine

thirty-four

3. Insert the number representations to make to make the statement true.

38 > _____ > _____

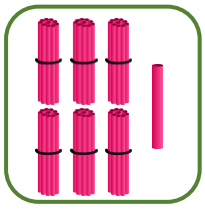 > _____ > _____

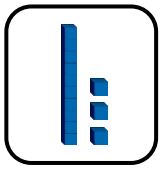

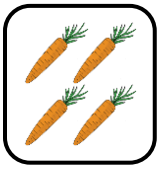

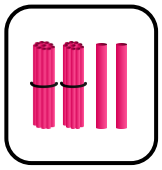

20

48

15