Think together

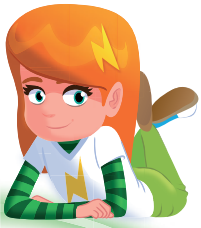

I think a polygon is a 2D shape with straight sides.

1 What labels could go on these boxes?

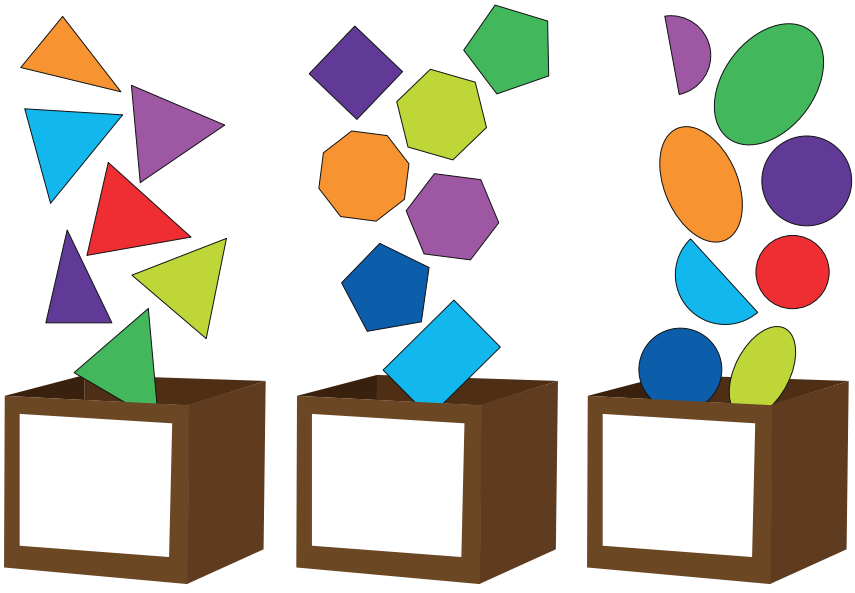

I know that circles, ovals and semi-circles are not polygons because they all have curves.

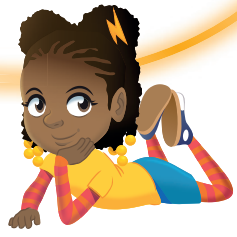

2 Sort these shapes into order by number of sides, from the fewest number of sides to the most.

A

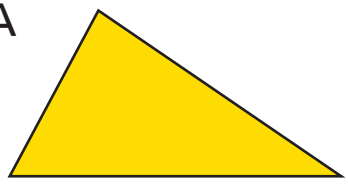

C

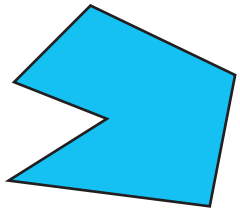

E

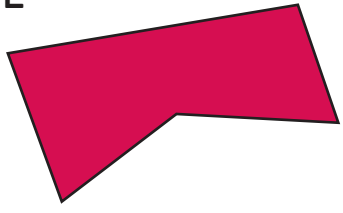

B

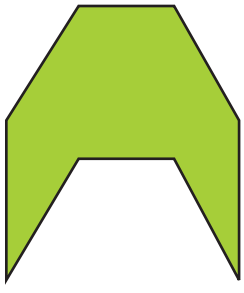

D

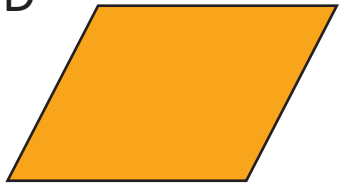

F

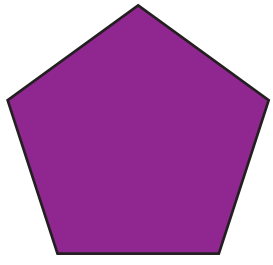

Fewest sides _____ Most sides

3 Think of your own ways of sorting these into two groups.

CHALLENGE

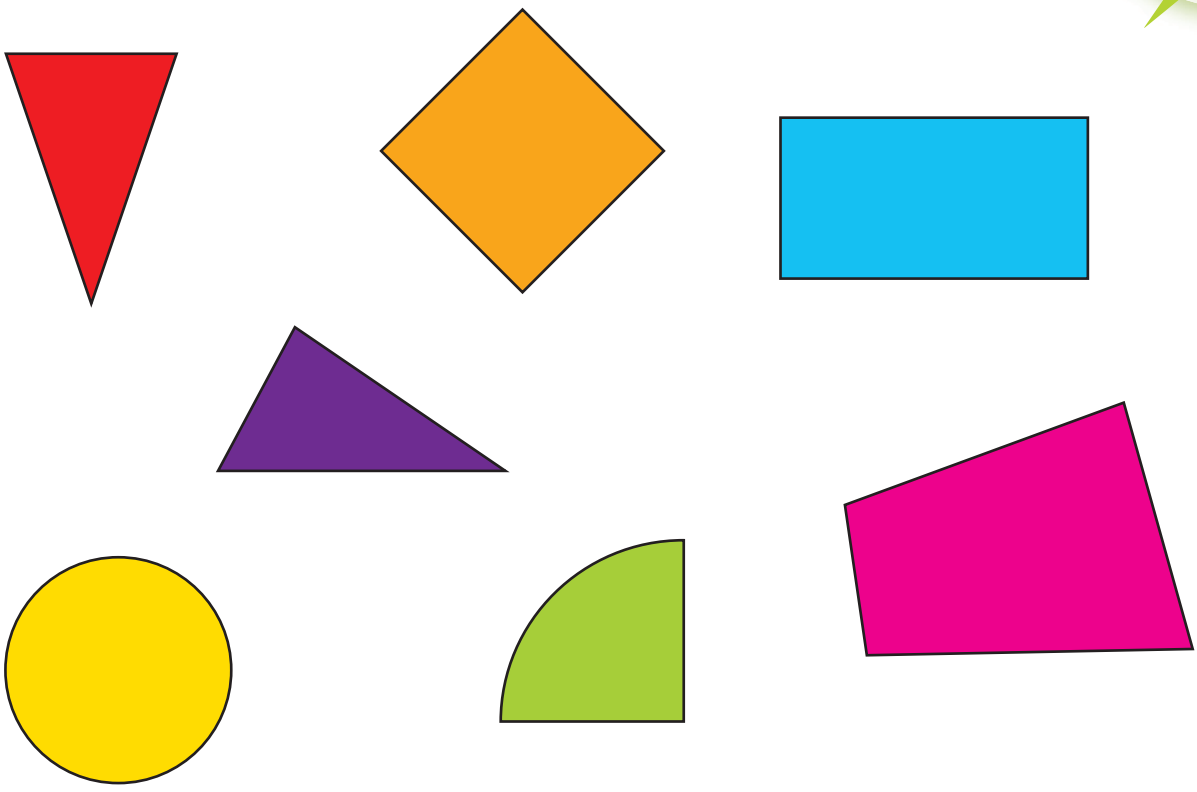

I thought of sorting them by symmetry.

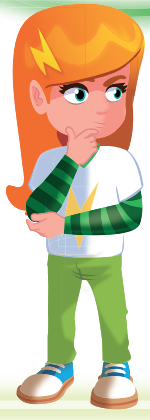

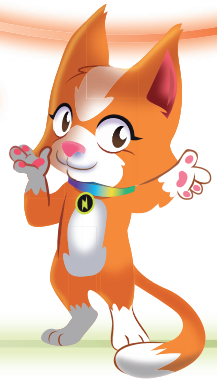

There are lots of different ways. Has someone else thought of a different way to sort them?