Think together

1.

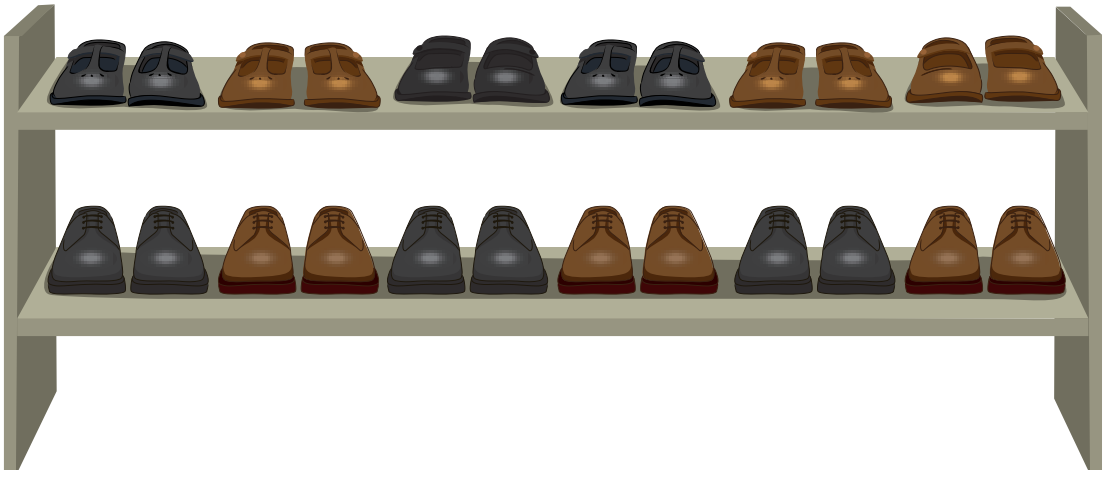

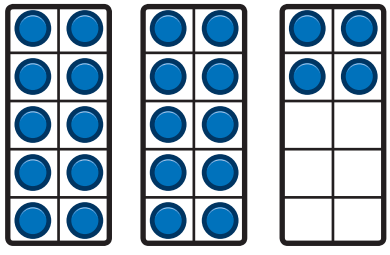

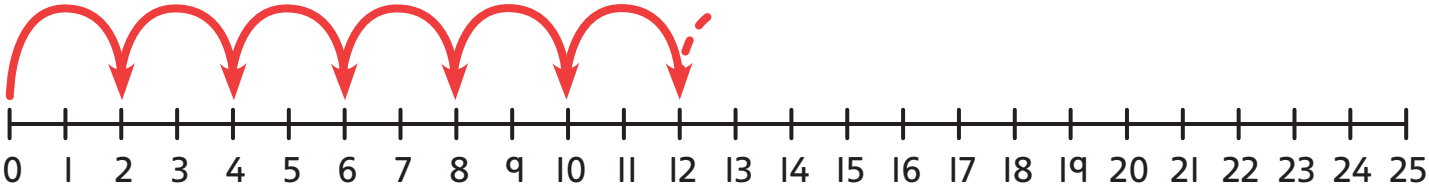

There are 12 pairs of shoes.

   How many shoes are there in total?

There are ☐ shoes in total.

2

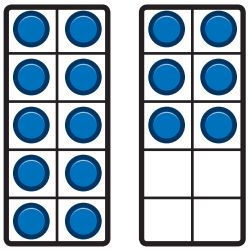

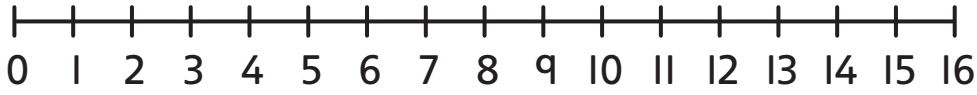

There are 16 shoes. How many pairs are there?

There are ☐ pairs of shoes.

CHALLENGE

3 Complete each number track.

a)

16	18		22		26	28		32

b)

	30	32			38		42	

c)

40			34	32		28

I can see all these numbers end in 0, 2, 4, 6 or 8. Is this always true?

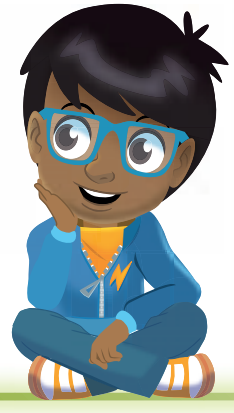