Reversible or irreversible change

- **Draw the change** for each object.
- Now decide whether it's a **reversible** or **irreversible change**, and why you think so.

Object	Draw the change each object goes through.	Is it a reversible or irreversible change? Why?
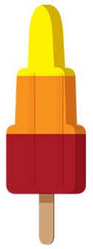	When an iced lolly melts...	
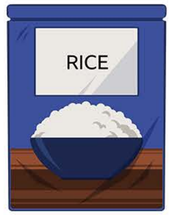	When we boil rice...	
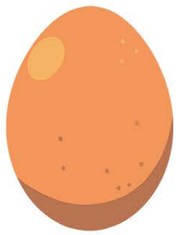	When we fry an egg...	

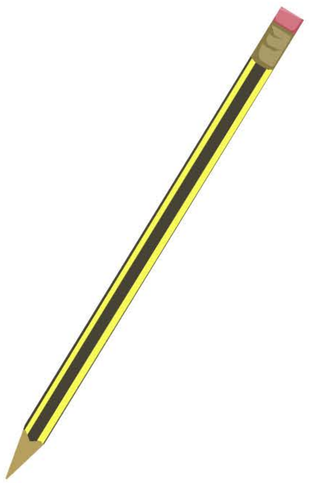

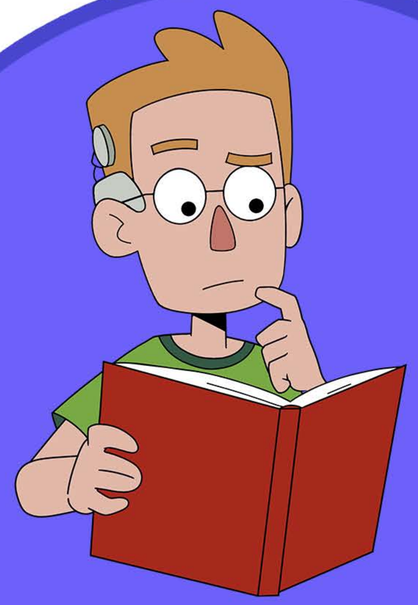